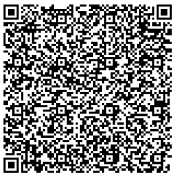

Verify answers

Count the Objects

Name: _____ Date: _____

How many objects are in each group? Write the number in the box.

1.

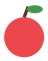

2.

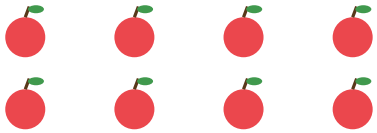

3.

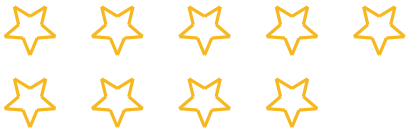

4.

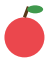

5.

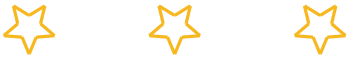

6.

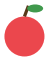

7.

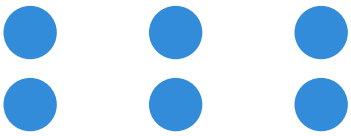

8.

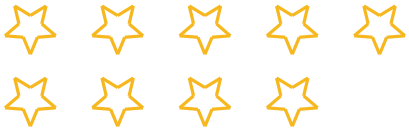

© 2026 printablesworld.com. All rights reserved. · Serial 33440415