
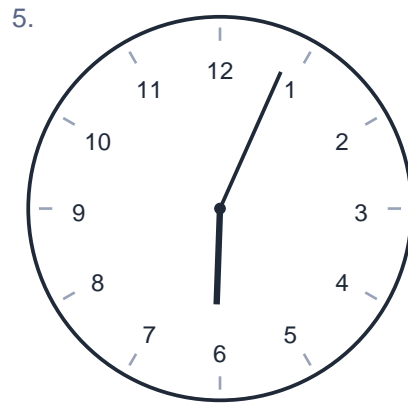
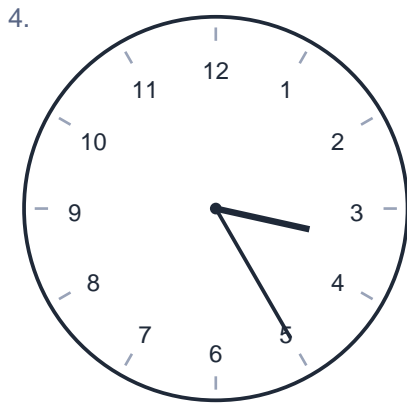

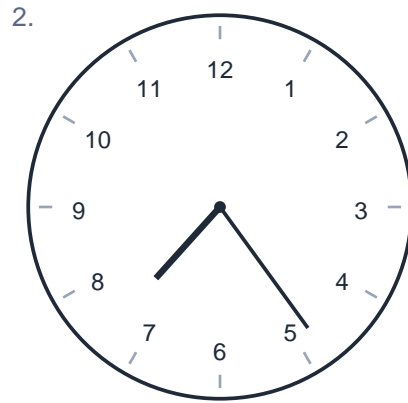
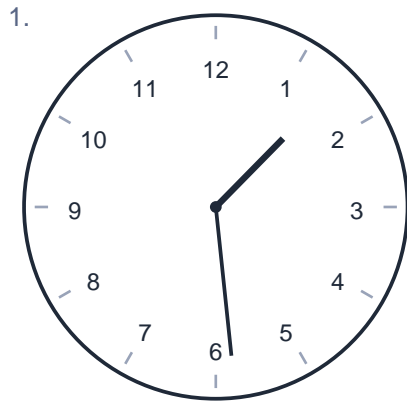


Telling Time

Name: _____ Date: _____




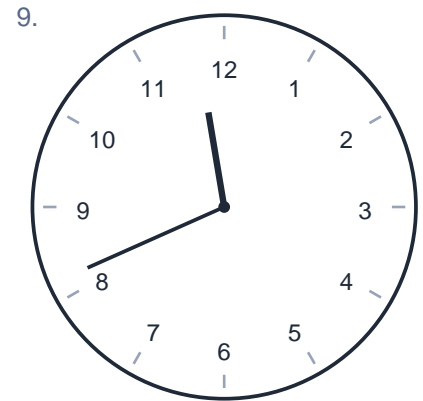
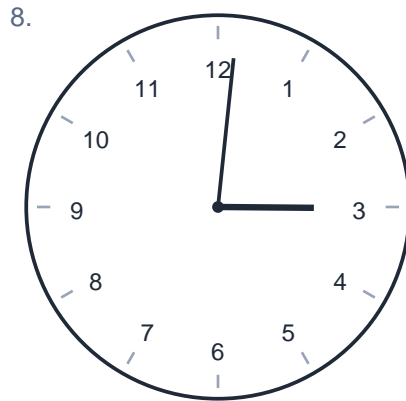
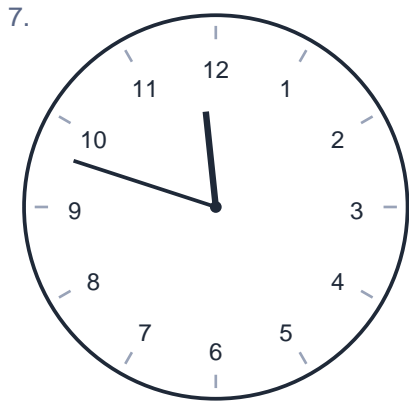
Write the time shown on each clock.



Telling Time

Name: _____ Date: _____



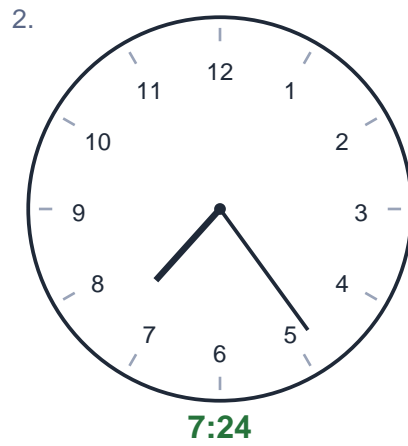

Write the time shown on each clock.



Telling Time

Name: _____ Date: _____

Write the time shown on each clock.



Telling Time

Name: _____ Date: _____

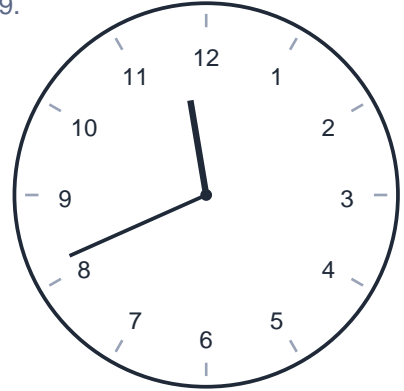
Write the time shown on each clock.

7.  **11:48**

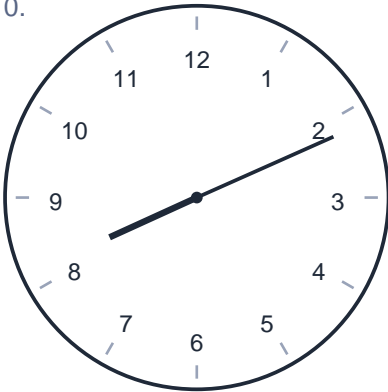
An analog clock with numbers 1 through 12. The hour hand is between 11 and 12, closer to 12. The minute hand points to the 8th tick mark, representing 48 minutes past the hour.

8.  **3:01**


An analog clock with numbers 1 through 12. The hour hand is exactly on the 3. The minute hand points to the 1st tick mark, representing 1 minute past the hour.

9.  **11:41**


An analog clock with numbers 1 through 12. The hour hand is between 11 and 12, closer to 12. The minute hand points to the 8th tick mark, representing 41 minutes past the hour.

10.  **8:11**

An analog clock with numbers 1 through 12. The hour hand is between 8 and 9, closer to 8. The minute hand points to the 2nd tick mark, representing 11 minutes past the hour.

11.  **10:18**

An analog clock with numbers 1 through 12. The hour hand is between 10 and 11, closer to 10. The minute hand points to the 3rd tick mark, representing 18 minutes past the hour.

12.  **9:52**

An analog clock with numbers 1 through 12. The hour hand is between 9 and 10, closer to 10. The minute hand points to the 10th tick mark, representing 52 minutes past the hour.