



# Telling Time

Name: \_\_\_\_\_ Date: \_\_\_\_\_

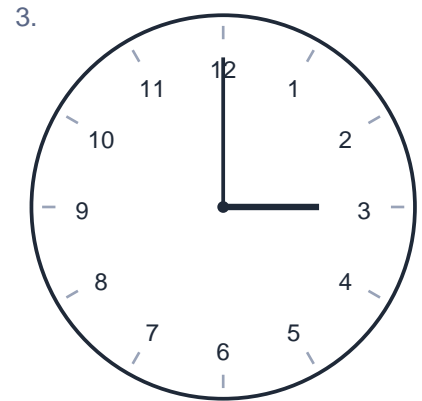
Write the time shown on each clock.




\_\_\_\_\_



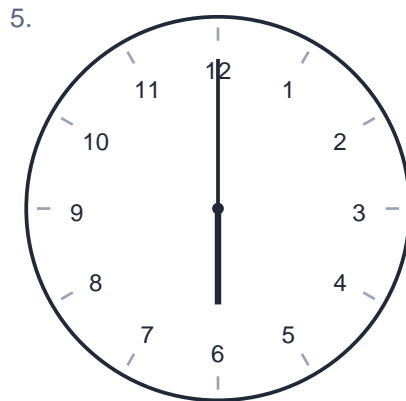
\_\_\_\_\_




\_\_\_\_\_



\_\_\_\_\_



\_\_\_\_\_

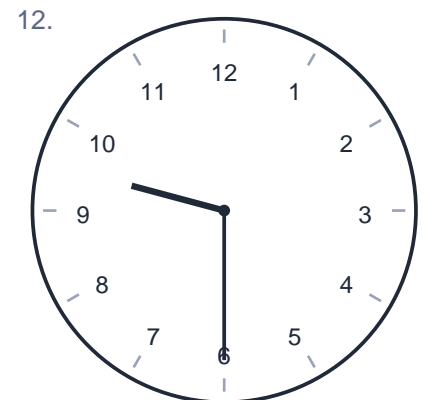


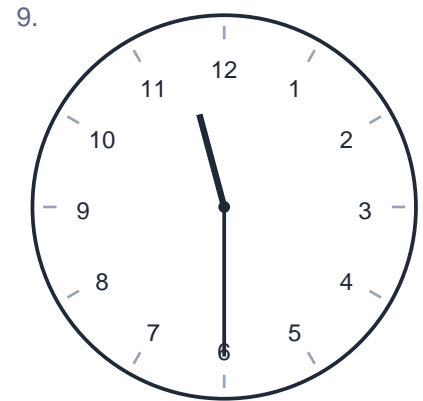
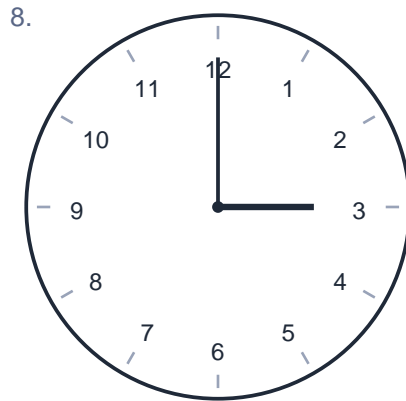
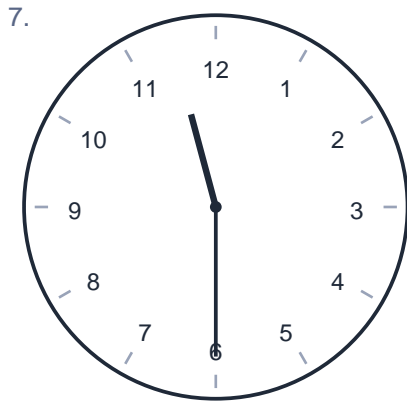


\_\_\_\_\_

# Telling Time

Name: \_\_\_\_\_ Date: \_\_\_\_\_

Write the time shown on each clock.



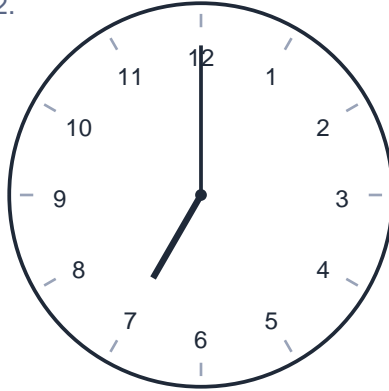
# Telling Time

Name: \_\_\_\_\_ Date: \_\_\_\_\_

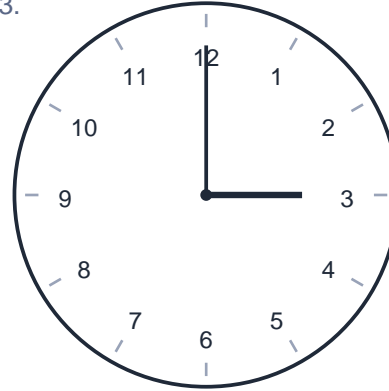
Write the time shown on each clock.

1.  **1:00**

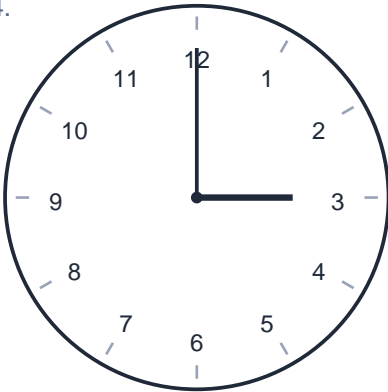
An analog clock with numbers 1 through 12. The hour hand is pointing exactly at the 1, and the minute hand is pointing exactly at the 12.

2.  **7:00**

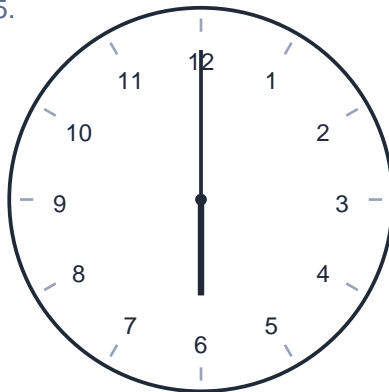
An analog clock with numbers 1 through 12. The hour hand is pointing exactly at the 7, and the minute hand is pointing exactly at the 12.

3.  **3:00**

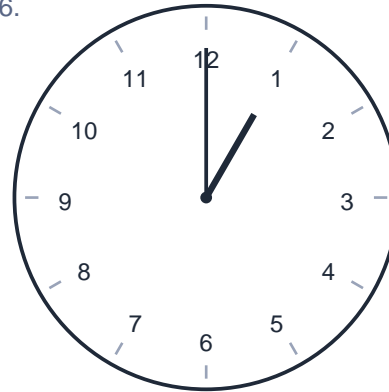
An analog clock with numbers 1 through 12. The hour hand is pointing exactly at the 3, and the minute hand is pointing exactly at the 12.

4.  **3:00**

An analog clock with numbers 1 through 12. The hour hand is pointing exactly at the 3, and the minute hand is pointing exactly at the 12.

5.  **6:00**

An analog clock with numbers 1 through 12. The hour hand is pointing exactly at the 6, and the minute hand is pointing exactly at the 12.

6.  **1:00**

An analog clock with numbers 1 through 12. The hour hand is pointing exactly at the 1, and the minute hand is pointing exactly at the 12.

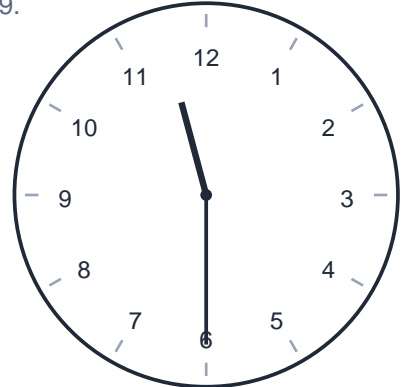
# Telling Time

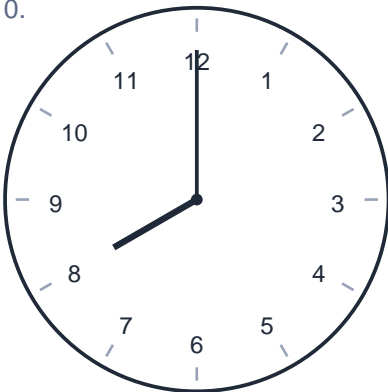
Name: \_\_\_\_\_ Date: \_\_\_\_\_


Write the time shown on each clock.

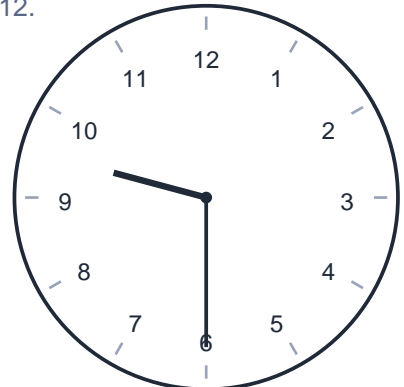
7.   
11:30

8.   
3:00

9.   
11:30

10.   
8:00

11.   
10:00

12.   
9:30